Finding the Missing Angle of Triangles Notes

Name _____

Triangle Sum Theorem: The sum of the interior angles of a triangle add up to _____°

We can use this knowledge to determine the missing measure of a triangle. Triangles not drawn to scale.

1) 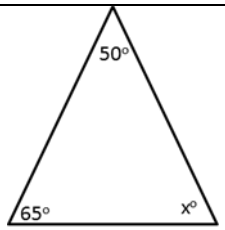	2) 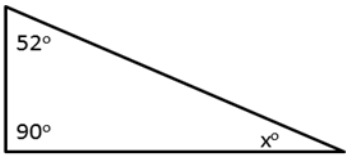	3) 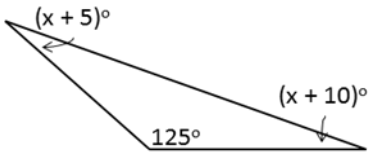

Pause the video and try these on your own!
Then press play and check your answers with a color pen

1) 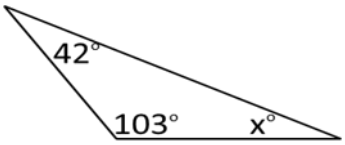	2) 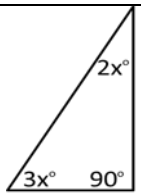	3) 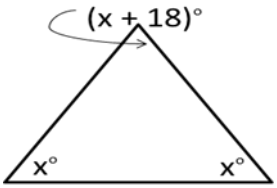