Remote Interior and Exterior Angles Notes

Name _____

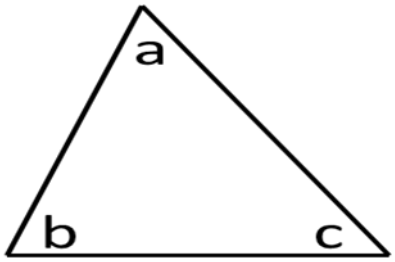

Vocabulary	Definition	In the Diagram Above
Exterior Angle	an angle formed by a side and the extension of an adjacent side	
Interior Angle	An angle inside a polygon	
Remote Interior Angles	the two nonadjacent interior angles of the exterior angle	

Find the missing angle.

1)

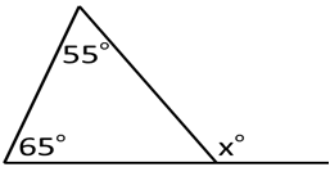

2)

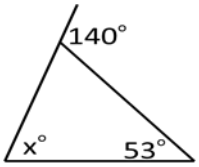

3)

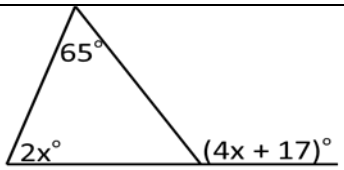

Pause the video and try these on your own!
Then press play and check your answers with a color pen

1)

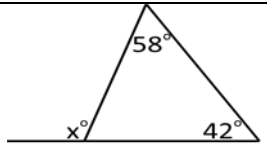

2)

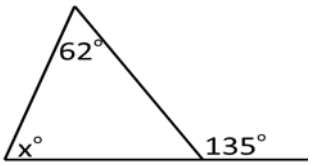

3)

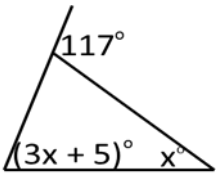