Finding the Missing Angle Notes

Name _____

Vocabulary	Picture	Equation
Complementary Angles	Two angles whose sum is 90° 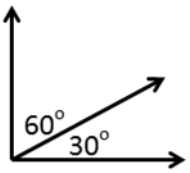	
Supplementary Angles	Two angles whose sum is 180° 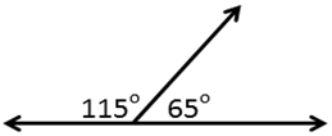	
Vertical Angles	Two angles that are opposite each other when two lines cross. They share the same vertex. Their measures are congruent. 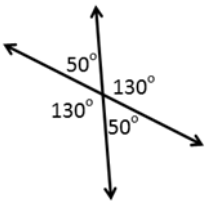	

Write and solve an equation to find the missing measure. (Not drawn to scale)

1) 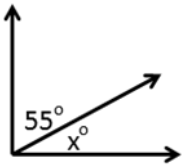	**2)** 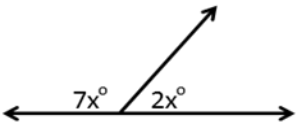	**3)** 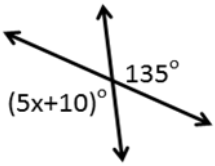

Pause the video and try these on your own!
Then press play and check your answers with a color pen

Write and solve an equation to find the missing measure. (Not drawn to scale)

1) 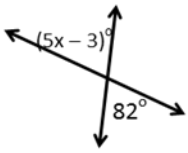	**2)** 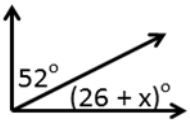	**3)** 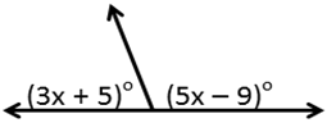