# Surface Area of Rectangular Prisms Notes

**Name**_____

**Surface Area** is measured in _____ units.

| | |
|---|---|
| 1. 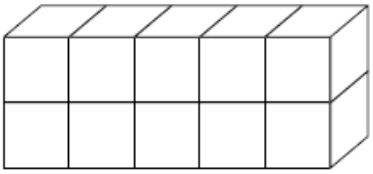 | Length? _____<br>Width? _____<br>Height? _____ |
| Area of the top face: | Area of the bottom face: |
| Area of the right face: | Area of the left face: |
| Area of the front face: | Area of the back face: |
| Total Surface Area of the Rectangular Prism: | |

| | |
|---|---|
| 2. 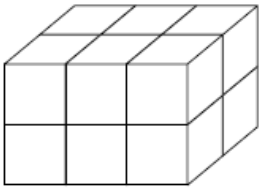 | Length? _____<br>Width? _____<br>Height? _____ |
| Area of the top face: | Area of the bottom face: |
| Area of the right face: | Area of the left face: |
| Area of the front face: | Area of the back face: |
| Total Surface Area of the Rectangular Prism: | |

**Formula for Surface Area of a Rectangular Prism:**

SA =

**Pause the video and try the problems on the back on your own!**
**Then press play and check your answers with a color pen.**

| | |
|---|---|
| 1. 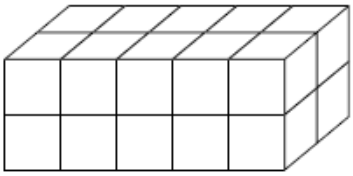 | Length? _____<br><br>Width? _____<br><br>Height? _____ |
| Area of the top face: | Area of the bottom face: |
| Area of the right face: | Area of the left face: |
| Area of the front face: | Area of the back face: |
| Total Surface Area of the Rectangular Prism: | |

Try these using the formula:

| | |
|---|---|
| 2. 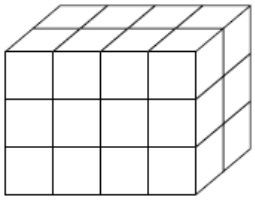 | 3. 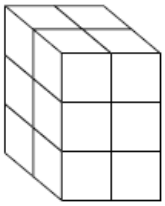 |
| 4. 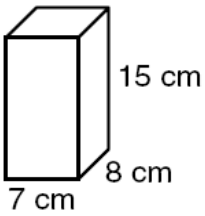  | 5. 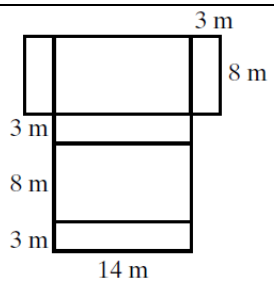  |