Triangle Sum Theorem Notes

Name _____

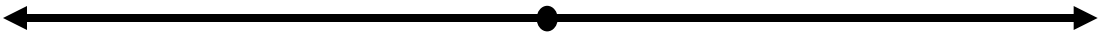

How many degrees are in a straight angle?

How does that straight angle relate to measures of the interior angle of a triangle?

We can use this knowledge to determine the missing measure of a triangle. Triangles not drawn to scale.

1) 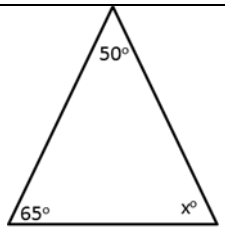	2) 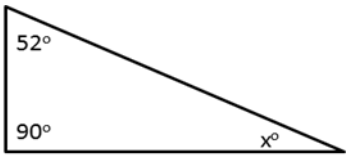	3) 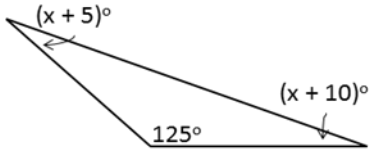

Pause the video and try these on your own!
Then press play and check your answers with a color pen

1) 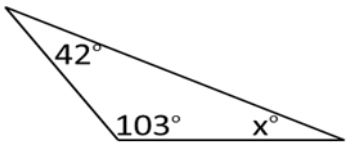	2) 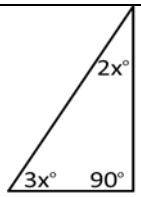	3) 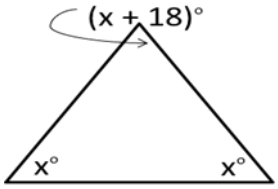